NAME _____ DATE _____

MORE OR LESS

Write the number. Draw extra circles or cross off (X) to show your answer.

Example:

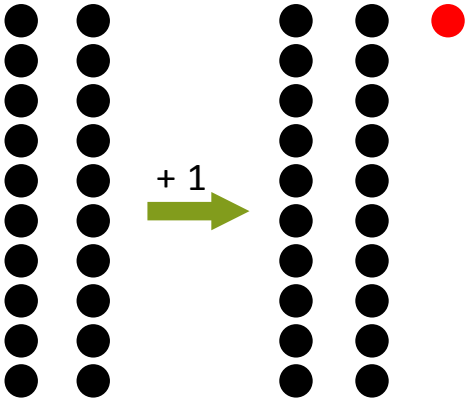

1 more than 20 is 21

1)

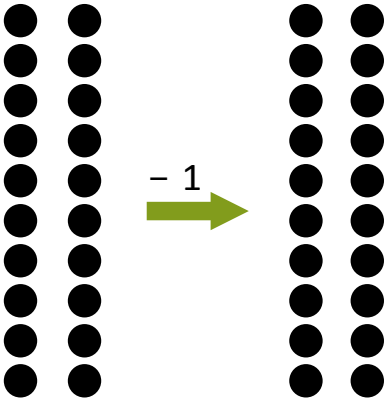

1 less than 20 is ____

2)

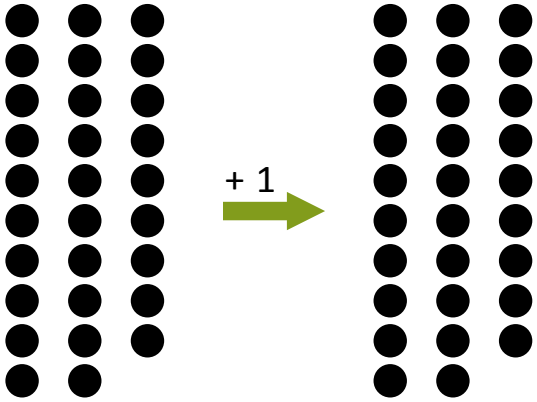

1 more than 29 is ____

3)

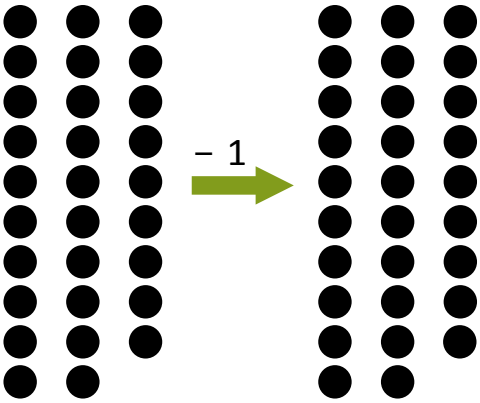

1 less than 29 is ____

4)

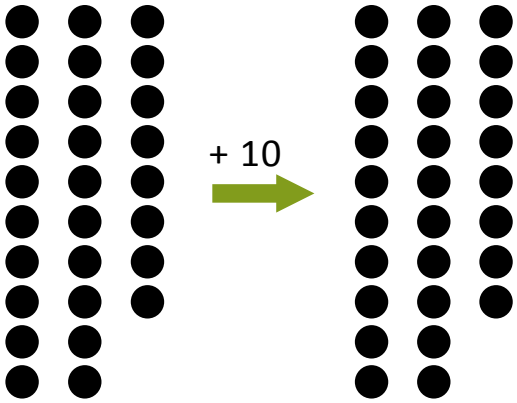

10 more than 28 is ____

edubuzzkids.com © 2013. All Rights Reserved.